academy for fashion careers

NID DAT PRE MOCK PAPER III

TIME ALLOWED : 3 hrs
M. M. : 100

Design Aptitude Test (DAT)- Prelims

Section 1: GAT (m.m. 30)

THIS IS AN INDICATIVE PAPER.
YOU ARE SUPPOSED TO ATTEMPT ALL QUESTIONS.
QUESTIONS 1 to 20 CARRY 1 MARK, Q21-25 CARRY 2 MARKS. THERE SHALL BE NO NEGATIVE MARKING.
MARK YOUR ANSWER BY ENCIRCLING AND SHADING THE CHOICE IN PEN ONLY.
Any other Way of marking Your Answer Shall Result in Cancellation of Those No. of Answer Attempted.
Any question having more than one answer/eraser marks/ink marks/overwriting etc. shall not be accounted for.

Q1. Match the following:

(i)	Pablo Picasso	(1)	French
(ii)	Michelangelo	(2)	Italy
(iii)	Claude Monet	(3)	England
(iv)	Vincent Van Gogh	(4)	Spain
(v)	Richard Wilson	(5)	Dutch

(a) ii-2, iv-5, v-1, iii-3, i-4 (b) ii-3, v-4, i-1, iii-2, iv-5 (c) i-3, iv-4, ii-2, v-5, iii- 1
(d) iii-1, i-4, v-3, iv-5,ii-2 (e) None of these

Q2. Identify the industry the given brand belongs to?
(a) FMCG (b) Consumer Durables (c) Automobile (d) Apparel (e) None of these

Q3. Identify the given brand?
(a) Adidas (b) BMW (c) IBM (d) Polo (e) None of these

Q4. To which county does the given logo belong?
(a) Italy (b) France (c) Japan (d) U.K. (e) none of these

Q5. Which of the following toy brands has been adapted from their native phrase meaning “Play Well’?
(a) Hamleys (b) Lego (c) Bandai Namco (d) Hasbro (e) none of these

Q6. ‘Taste the Rainbow’ is the tagline for?
(a) Gems (b) Poppins (c) Skittles (d) MnM (e) None of these

Q7. Which of the following are NOT owned by Nestle?
(a) Boost (b) Maggi (c) Cheerios (d) Buitoni (e) none of these

Q8. ‘Shodo’, a traditional Japanese art form deals with?

(a) wood block printing (b) ceramic sculptures (c) ink paintings (d) calligraphy (e) None of these

Q9. "To be born again", sang Gibreel Farishta tumbling from the heavens, "First you have to die". Identify the famous literary work that opens with the given lines:

(a) Satanic Verses (b) The Great Gatsby (c) Pride & Prejudice (d) Paradise (e) none of these

Q10."ACE AGAINST ALL ODDS" is the autobiography of?
(a) Milkha Singh (b) Saina Nehwal (c) Deepa Mallik (d) Sania Mirza (e) none of these

Q11. 'Singhi Chham' & "Hojagiri' are the types of?

(a) traditional sweets (b) folk dances (c) musical drums (d) traditional shawls (e) None of these

Directions Q12-14:

Eight Boxes P, Q, R, S, T, U, V and W are placed one above another in a stack. Each of them is different colour i.e. Red, Blue, Green, Pink, Yellow, White, Orange and Grey But not necessary in same order. Box P which is Blue colour placed just above box which has Orange colour. Three boxes are placed between Orange colour box and Box T. Box S placed just above box Q which is Green colour. More than three boxes placed between Box T and Box Q. Two boxes are placed between Grey colour box and White colour box. Box U placed just above box V, Which is Red colour. Two boxes placed between box W and Box U. Box W is placed above Box U. Box R is pink colour and does not placed just below white colour box.

Q12. Which of the following box is placed just above box P?

(a) U (b) V (c) T (d) R (e) None of these

Q13. Find the incorrect combination?
(a) W- Grey (b) P- Blue (c) T- White (d) Q- Green (e) none of these

Q14. Which of the following represents 2nd from top & 2nd from bottom pair?

(a) W-Q (b) S-R (c) P-W (d) R-S (e) none of these

Q15.

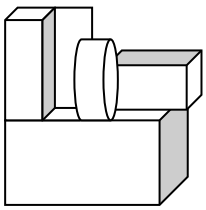

Count the number of surfaces in the given figure, assuming that there will be no extra add ons on the sides not seen.

(a) 20 (b) 21 (c) 22 (d) 23 (e) none of these

Directions Q16-Q18:

- There are 3 poles on each side of the road.
- These six poles are labelled A, B, C, D, E and F.
- The poles are of different colours namely - Golden, Silver, Metallic, Black, Bronze and White.
- The poles are of different heights.
- E, the tallest pole, is exactly opposite to the golden coloured pole.
- The shortest pole is exactly opposite to the metallic coloured pole.
- F, the black coloured pole, is located between A and D.
- C, the bronze coloured pole, is exactly opposite to A.
- B, the metallic coloured pole, is exactly opposite to F.
- A, the white coloured pole, is taller than C but shorter than D and B.

Q16. What is the colour of the tallest pole?
(a) Metallic (b) Black (c) Golden (d) Silver (e) None of these

Q17. Which is the right combination for shortest pole?

(a) A- Black (b) F- Black (c) D- White (d) C- Bronze (e) none of these

Q18. Which two colour poles are opposite each other?
(a) Silver- Golden (b) Silver- Black (c) Silver- Bronze (d) Silver- Metallic (e) None of these

Directions Q19-20:
In a city, Taj Mahal was to the north-west of Hawa Mahal. Char Minar was in the east of Taj Mahal which was towards the south of Disneyland. Imambara was towards the south-west of Char Minar such that it was situated towards the east of Hawa Mahal. Qutub Minar was 20 km towards the north of HawaMahal, which was 4 times the distance between Hawa Mahal and Imambara. Inner circle was the mid point between Taj Mahal and Char Minar and also Hawa Mahal and Qutub Minar. The distance between Disneyland and Taj Mahal was half of the distance between Qutub Minar and Inner circle.
Q19. Which of the following is in SE of Qutub Minar?
(a) Taj Mahal (b) Char Minar (c) Imambara (d) Both B & C (e) None of these
Q20. If the distance between the inner circle & Taj Mahal is 12km, find the distance between Disneyland & Qutub Minar.
(a) data inadequate (b) 13km (c) 1300m (d) √169 km (e) none of these
Directions Q 21-25: Refer to the given images and answer the following questions:

(a) 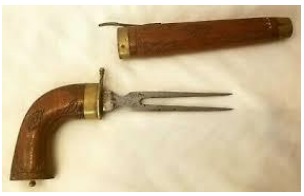
(b) 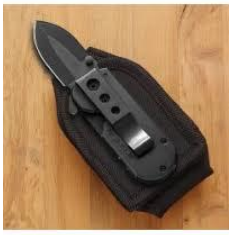
(c) 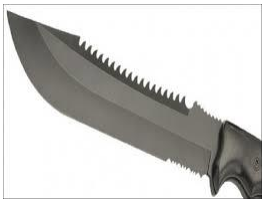

(d) 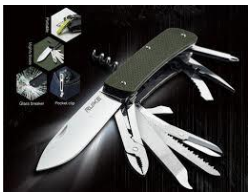
(e) 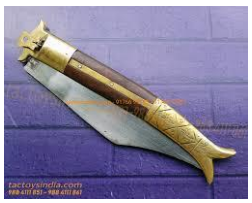

Q21. Which word best describes the image (c)?
(a) Dangerous (b) Diabolic (c) Dual (d) Risky (e) None of these

Q22. Which image is best suited for the word SURPRISE?
(a) A (b) B (c) D (d) E (e) None of these

Q23. Which word best describes the image (D)?
(a) Clutter (b) Versatile (c) Multi Tasking (d) Handy (e) none of these

Q24. Which word best describes the image (b)?
(a) Lethal (b) Portable (c) Disguise (d) Convenient (e) None of these

Q25. Which of the following words does not describe the image (e)?

(a) Royal (b) Vintage (c) Safe (d) Ornamental (e) None of these

academy for fashion careers

NID DAT PRE MOCK TEST PAPER III
Design Aptitude Test (DAT)- Prelims

Section 2: CAT (m.m.70)

YOU ARE SUPPOSED TO ATTEMPT ALL QUESTIONS.

You may use dry colours only wherever required or asked for. You shall be marked on your drawing & illustration skills, creative imagination, technical skills, attention to details, uniqueness, originality and innovative ideas.

Q1. Illustrate in black & white only 5 different ways of making use of your old shirt other than using it as a duster or mop.

(10marks)

Q2. Design and Illustrate in colour futuristic eyewear for any two of the given categories:

(a) 10 year olds (b) 20s (c) 40s (d) 60s

You must elaborate how does your design address the futuristic aspect in its design.

(12.5 + 12.5=25 marks)

Design1.

Design 2.

Q3. Illustrate a poster in black & white only to advertise for any ONE of the products designed by you in Ques no. 2 above. (11 marks)

Q4. We as grownups often reflect back on our favourite fairy/ folk tales and many a times based on our understanding of life as we come to know, feel that certain messages/ lessons given by them need to change as regards change in time. Illustrate in the form of visual story (in the given 8 frames), in black & white only, your modern take on any ONE of your favourite fairy/ folk tale that your grew up with. You must highlight the twist that you are introducing in the same in the form of 3 line description as well.

(24 marks)